The number line to 10,000

1

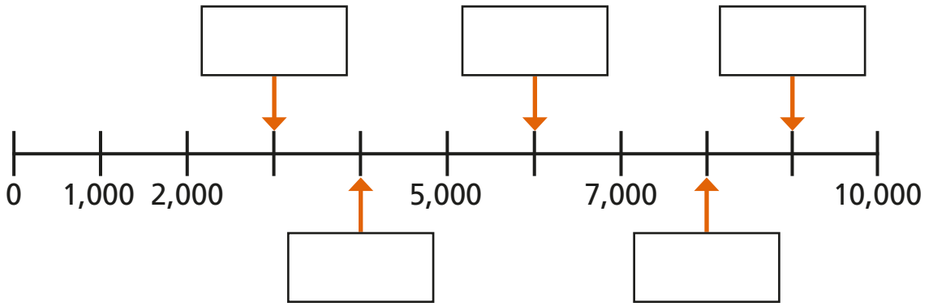

What numbers are the arrows pointing to?

2 What numbers are the arrows pointing to?

a)

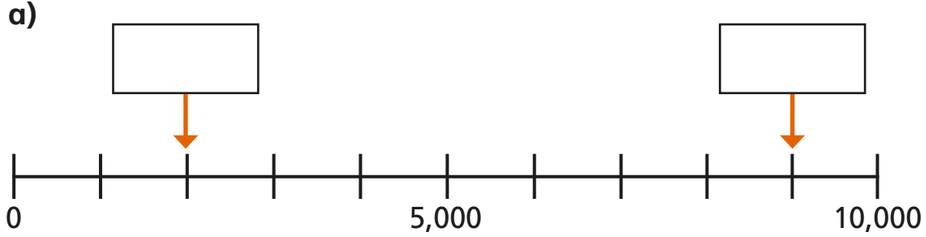

b)

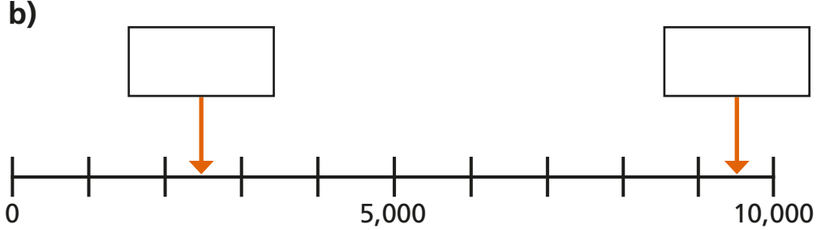

3

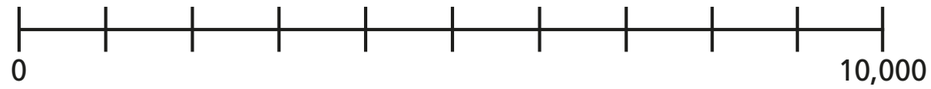

Label the number line with these numbers.

3,000 500 5,000 7,000

4 What is the value of A on each number line?

a)

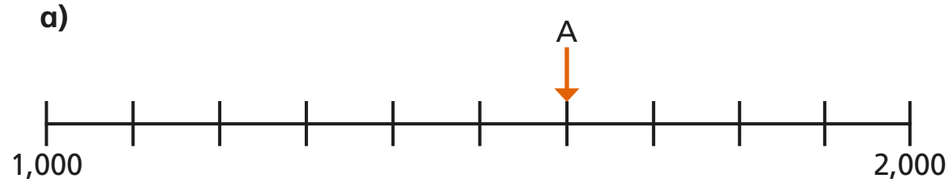

Circle your answer.

5,000 **6,000** **1,600** **1,500**

b)

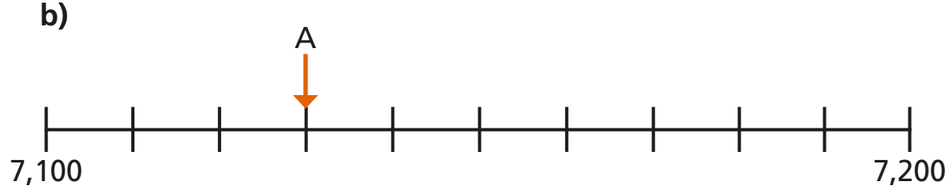

A = ☐

© White Rose Maths 2019

5

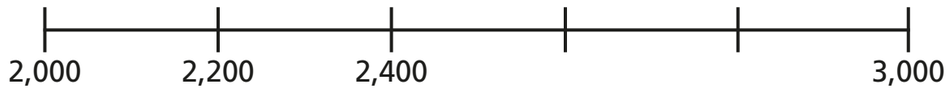

Complete the number line.

6

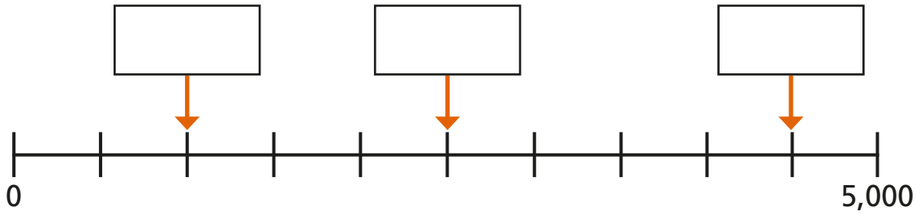

What numbers are the arrows pointing to?

7

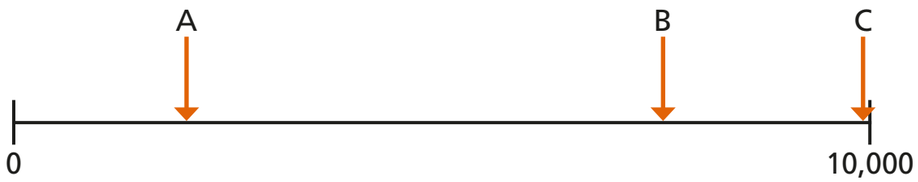

a) Estimate the values of A, B and C.

A = ☐ B = ☐ C = ☐

b) D is greater than A but less than B

Write three possible values of D.

_____

8

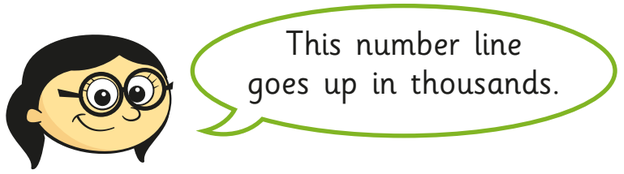

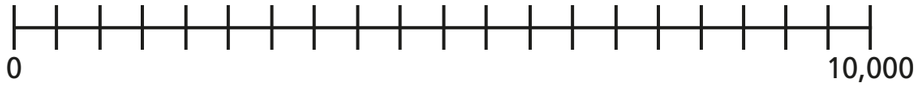

Is Annie correct?

Explain your answer.

_____

_____

_____

9 What could the missing numbers be?

a)

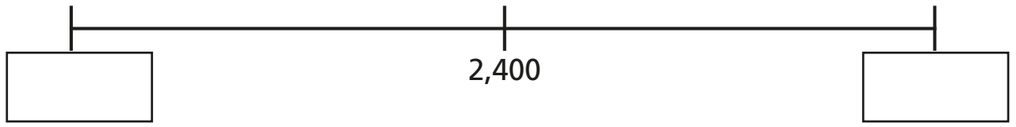

b)

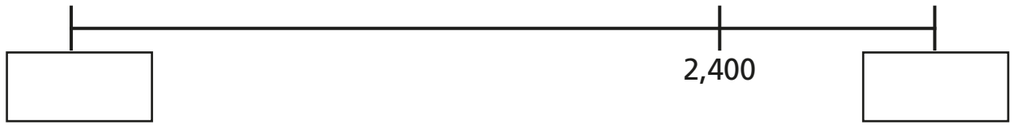

© White Rose Maths 2019